Worksheet B - Rhythm

Add up the number of beats and write it inside the circle.

a) 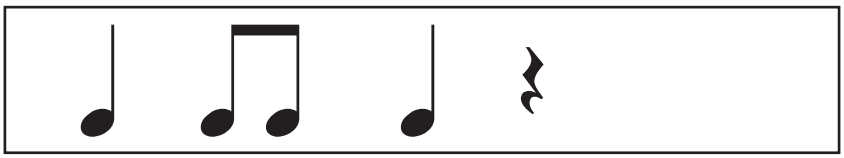 = 4

b) 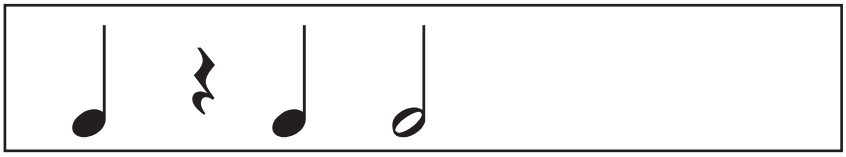 = ◯

c) 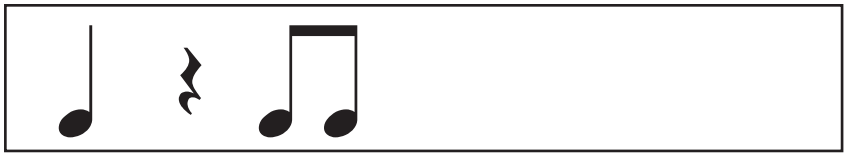 = ◯

d) 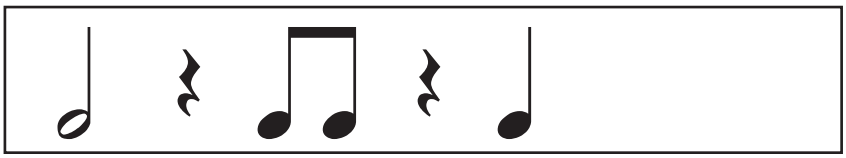 = ◯

e) 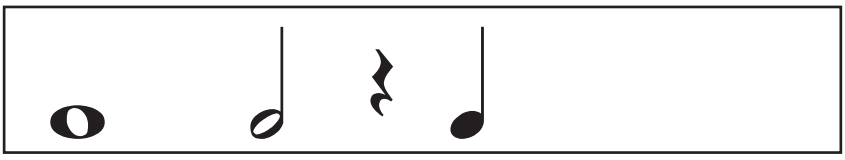 = ◯

f) 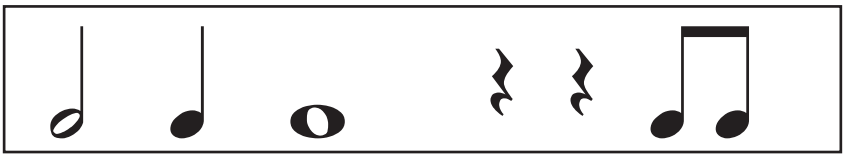 = ◯

Copyright 2009 © Bumblebees Publishing